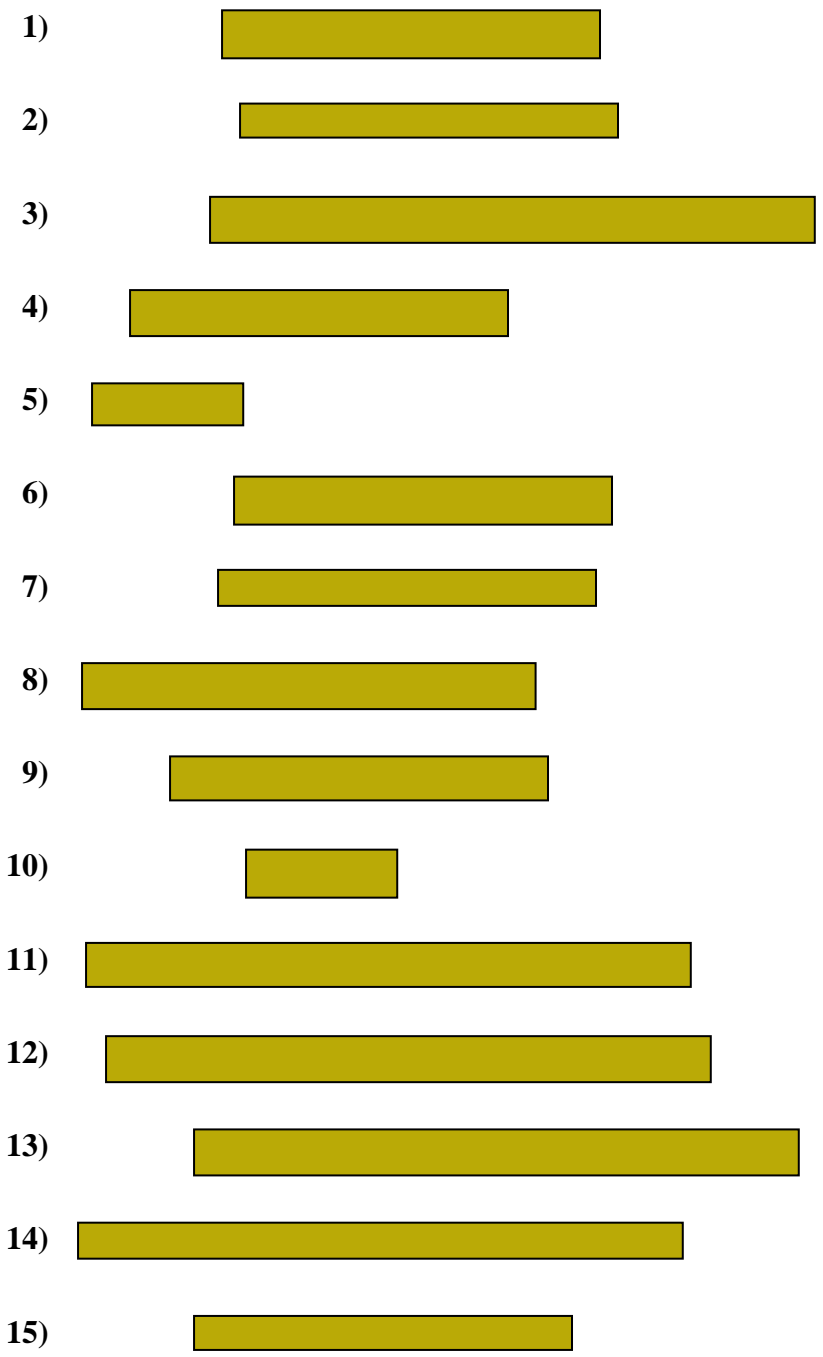

Measure each of the bars (in centimeters) and then generate a line plot based on the information.

Line Plot

Answers

1. _____
2. _____
3. _____
4. _____
5. _____
6. _____
7. _____
8. _____
9. _____
10. _____
11. _____
12. _____
13. _____
14. _____
15. _____

1-10	93	87	80	73	67	60	53	47	40	33
11-15	27	20	13	7	0					

Measuring and Plotting

Name: **Answer Key**

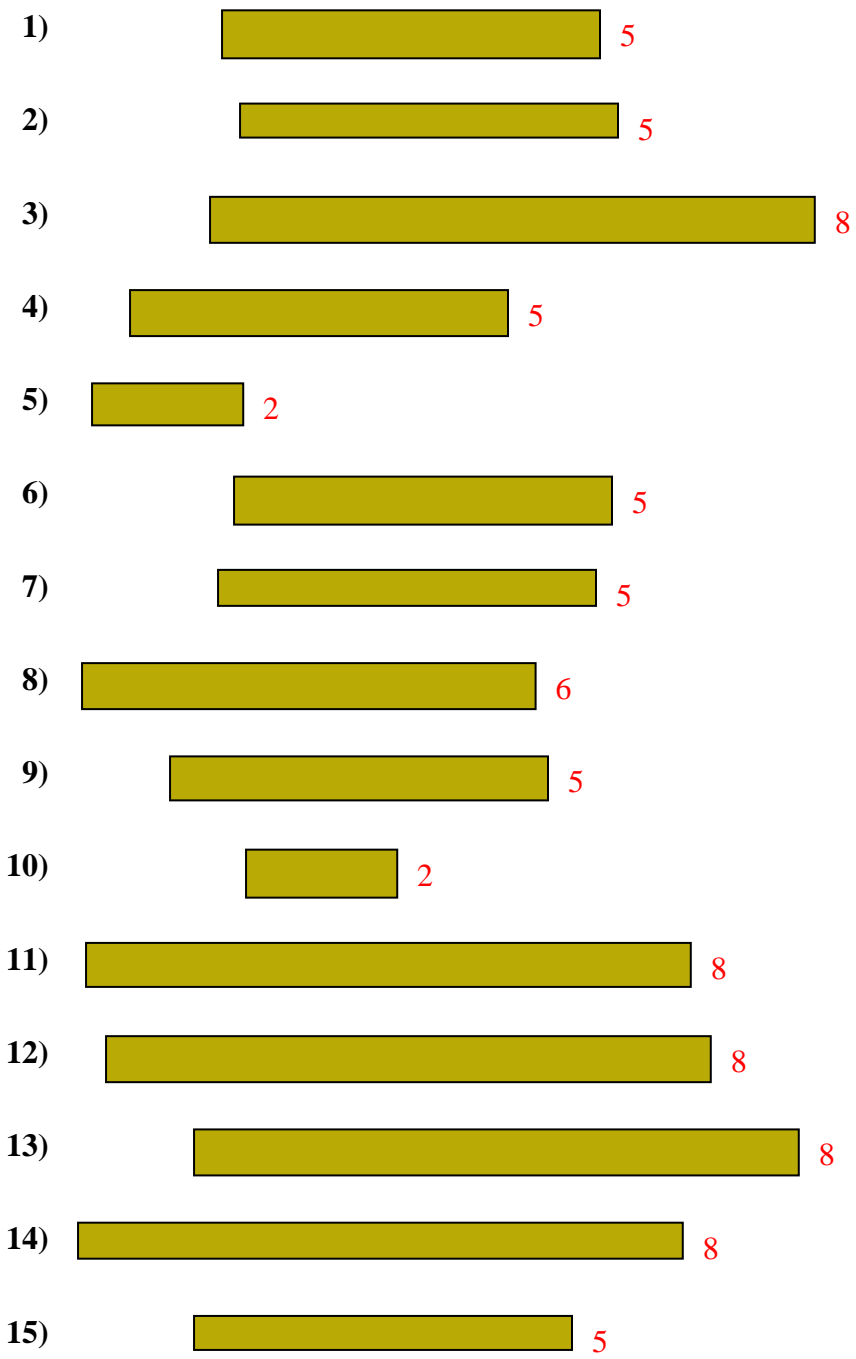

Measure each of the bars (in centimeters) and then generate a line plot based on the information.

Line Plot

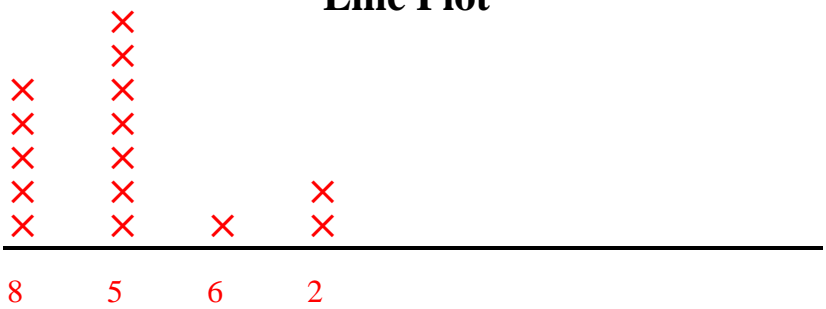

Answers

1. 5
2. 5
3. 8
4. 5
5. 2
6. 5
7. 5
8. 6
9. 5
10. 2
11. 8
12. 8
13. 8
14. 8
15. 5

1-10	93	87	80	73	67	60	53	47	40	33
11-15	27	20	13	7	0					